LEO PLANETARIA™
www.leoplanetaria.com

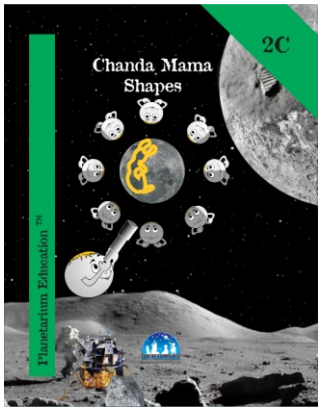

Chanda Mama Shapes

Max. Duration: 00min
Max. Marks: 00
Date:____/____/_____

Name: _____

Class: _____ Sec: _____ Roll No:_____

1. Match the following alphabets with the drawings and pictures of the shapes of the Moon.

1	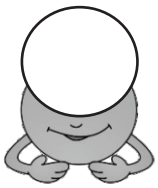	C	A	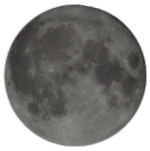
2	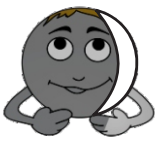	O	B	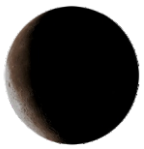
3	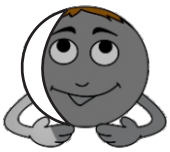	D	C	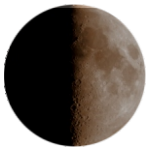
4	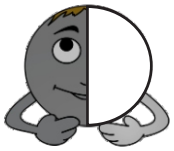	Ɔ	D	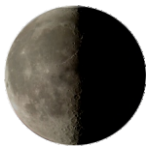
5	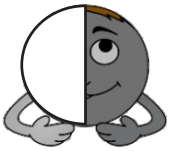	ᗡ	E	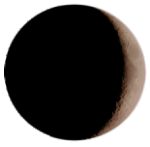

2. Match the shapes of the Moon with their festivals.

1 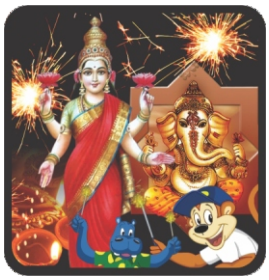 **Diwali**

2 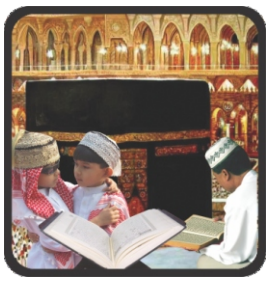 **Eid**

3 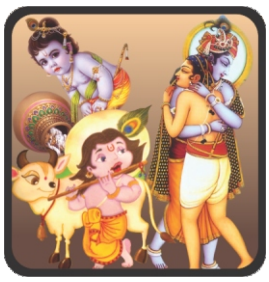 **Janmashtami**

4 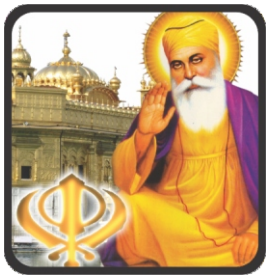 **Guru Purab**

A 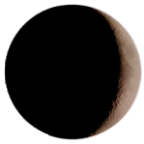

B 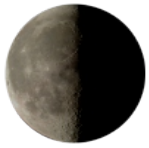

C 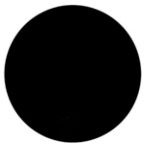

D 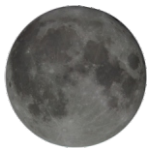

3. Is there air to breathe on the Moon?

(A) Yes (B) No

4. Is there water to drink on the Moon?

(A) Yes (B) No

5. Tick mark the missing waxing phase of the Moon.

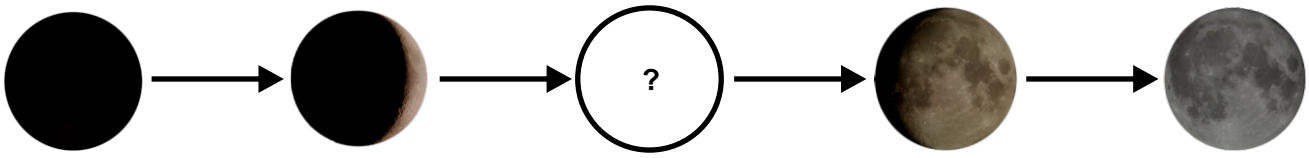

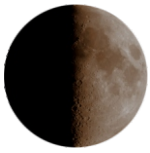

(A)

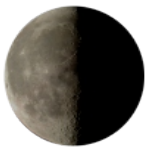

(B)

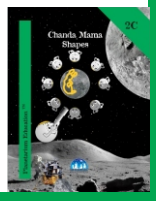

6. Tick mark the missing waning phase of the Moon.

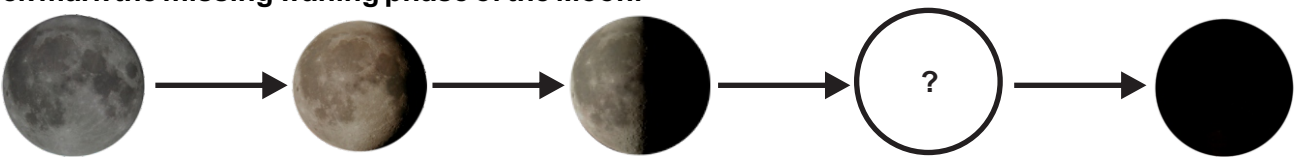

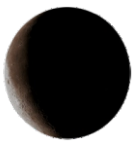

(A)

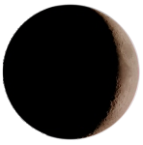

(B)

7.

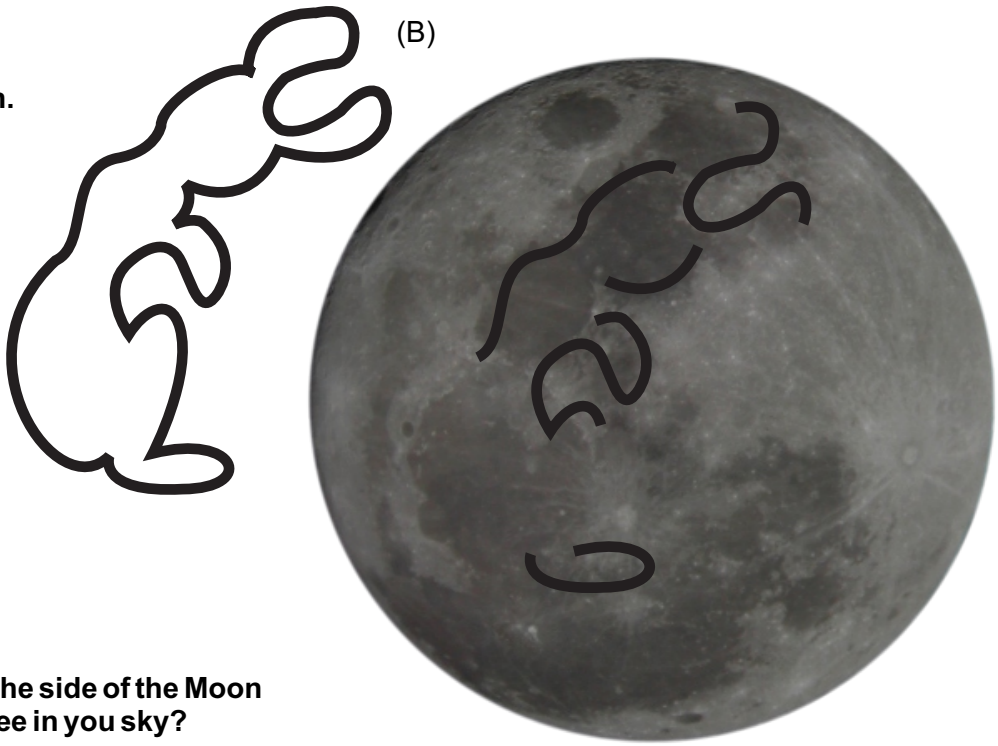

Draw on the Moon.

8. What do you call the side of the Moon that you always see in you sky?

(A)

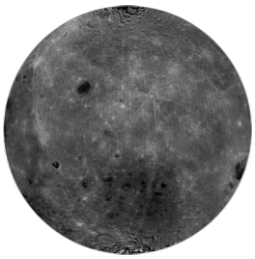

Far Side

(B)

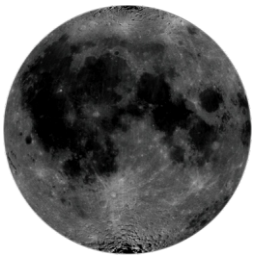

Near Side

9. Which of the following pictures are correct about the size of the Moon?

(A)

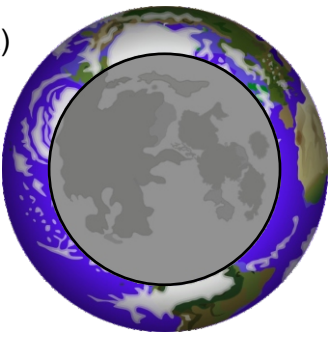

(B)

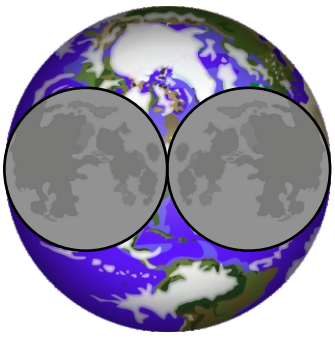

(C)

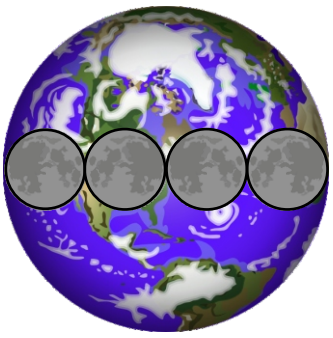

10.

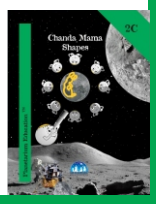

Does the Moon produce its own light like the Sun?

(A) Yes (B) No

11.

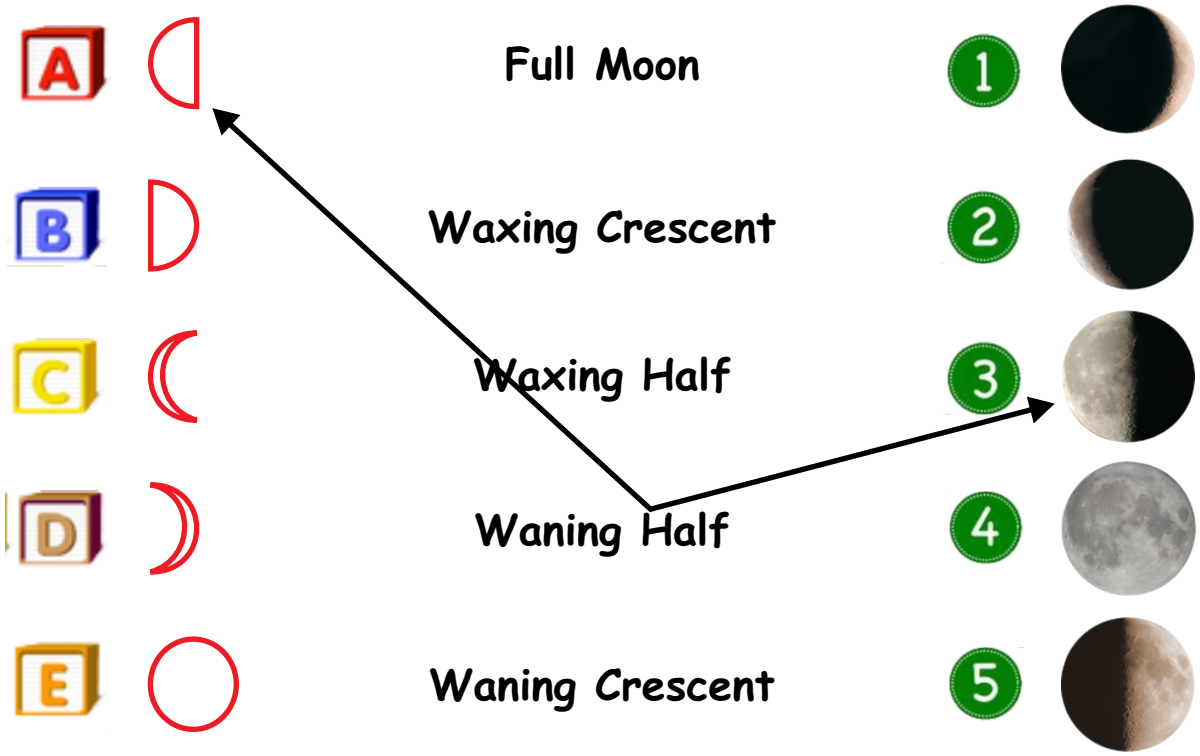

Match the Following

12.

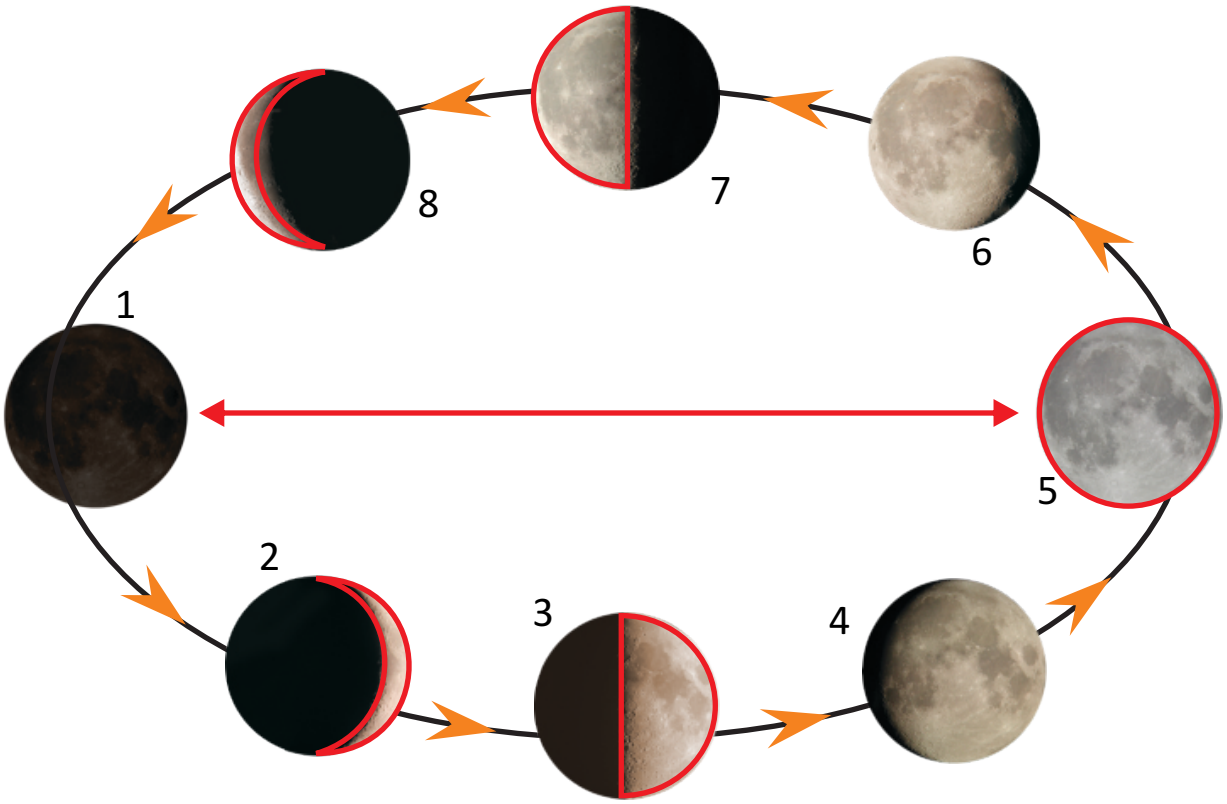

Match the Opposite Phases